Music Homework

Name: _____

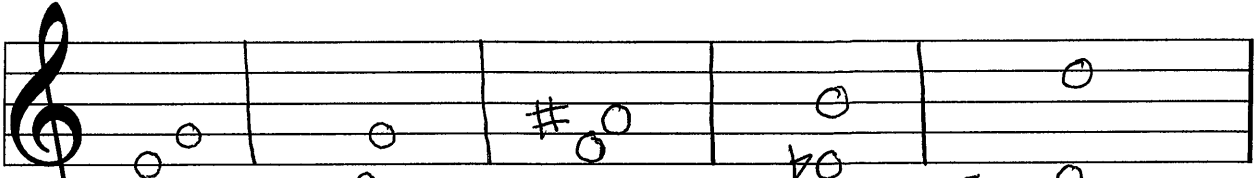

Name the Interval.

(A)

1. _____ 2. _____ 3. _____ 4. _____ 5. _____

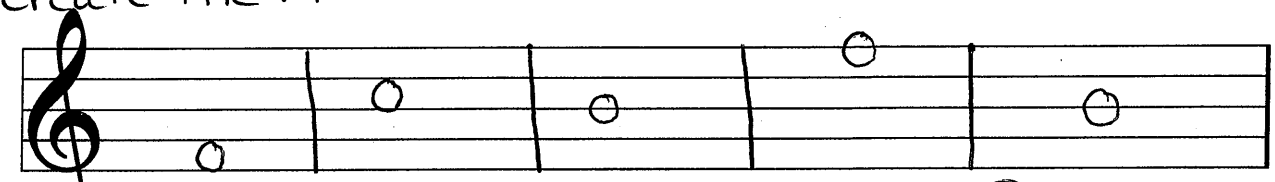

Create the Interval.

(B)

(1) Perfect 5th up (2) Major 3rd down (3) Minor 2nd up (4) Octave down (5) Unison

CONSTRUCTING SCALES

(C)

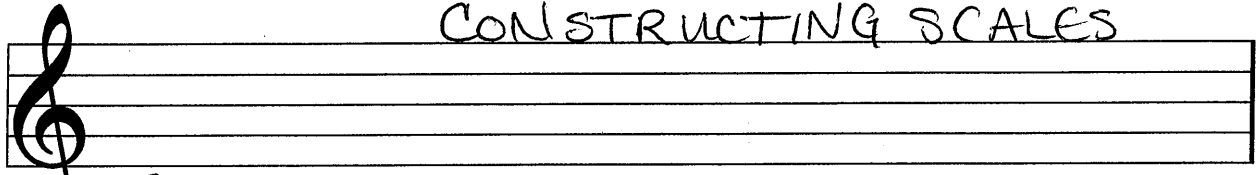

C _ _ _ _ _ _ _

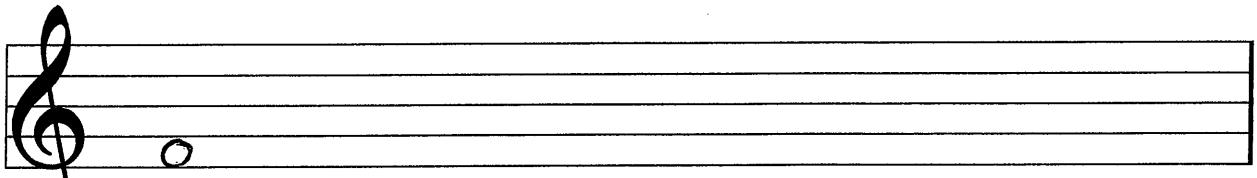

F _ _ _ _ _ _ _

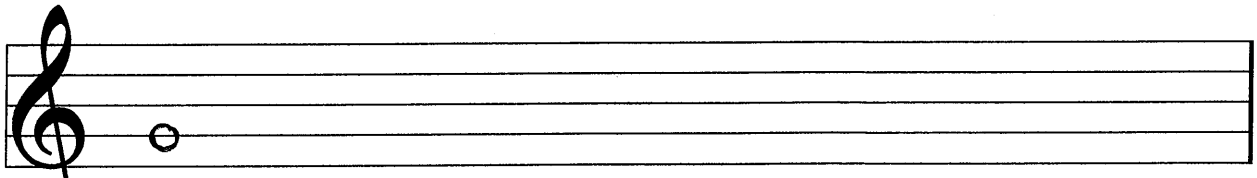

G _ _ _ _ _ _ _

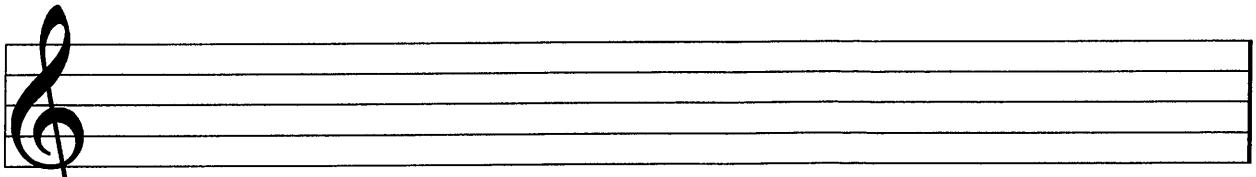

B♭ _ _ _ _ _ _ _